Measurement: Time

Lesson 3

Telling the time to 5 minutes

Starter

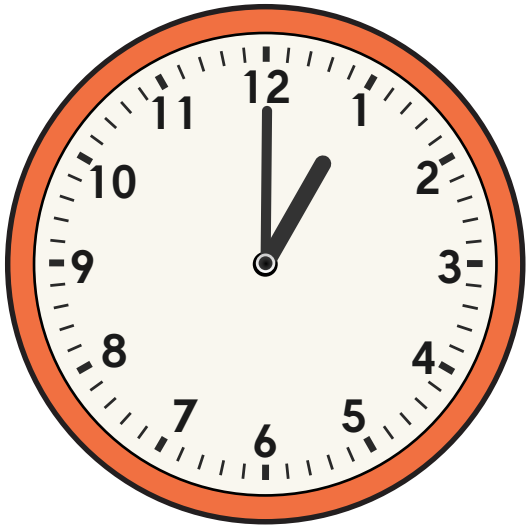

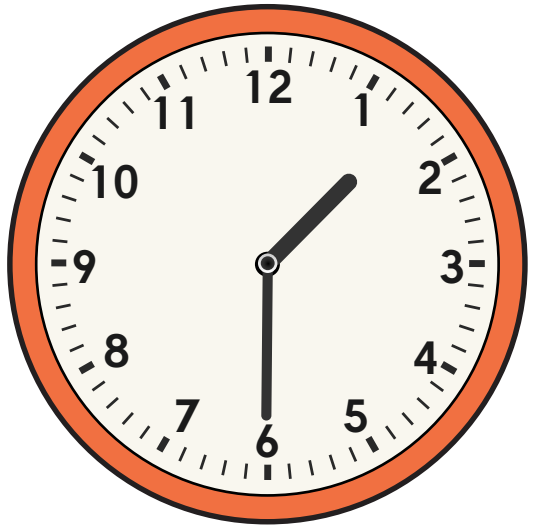

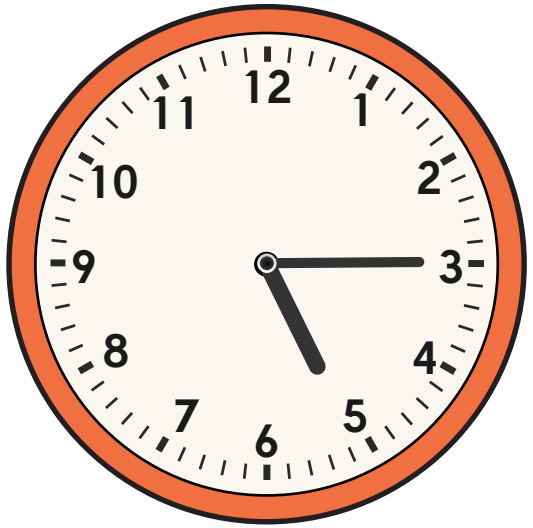

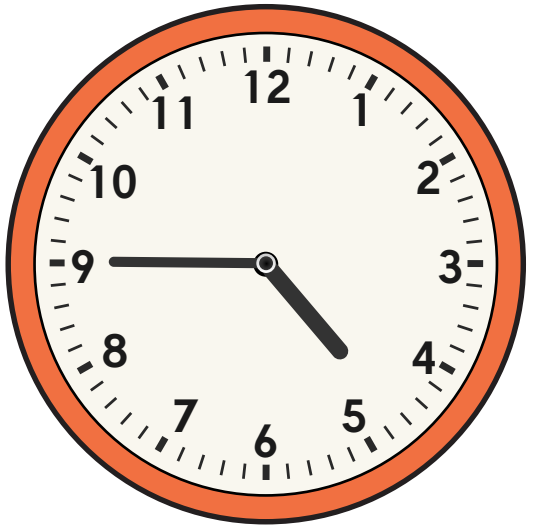

What time is being shown by each clock? What can you remember about the minute and hour hand?

Starter

answers

The minute hand is the longer hand.

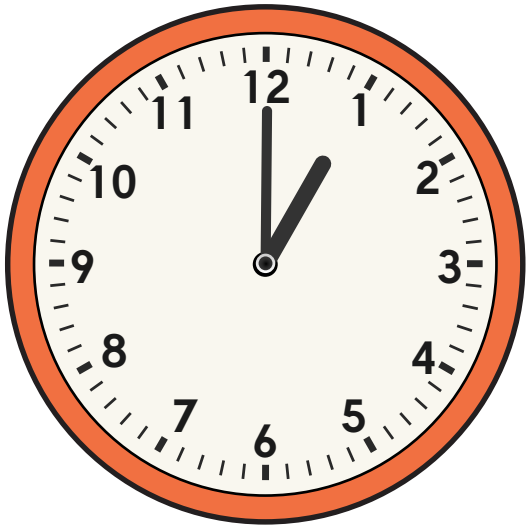

One o'clock

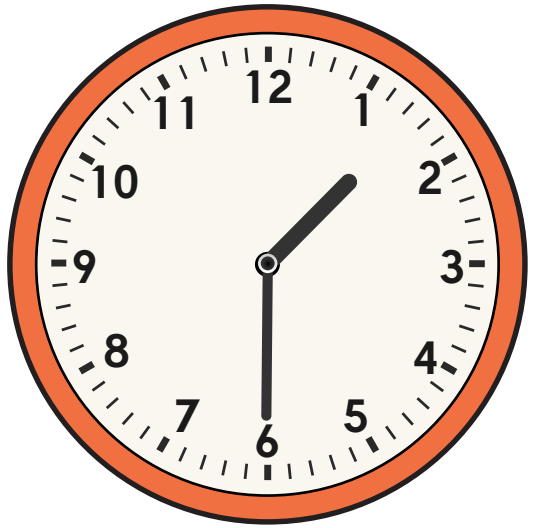

Half past one

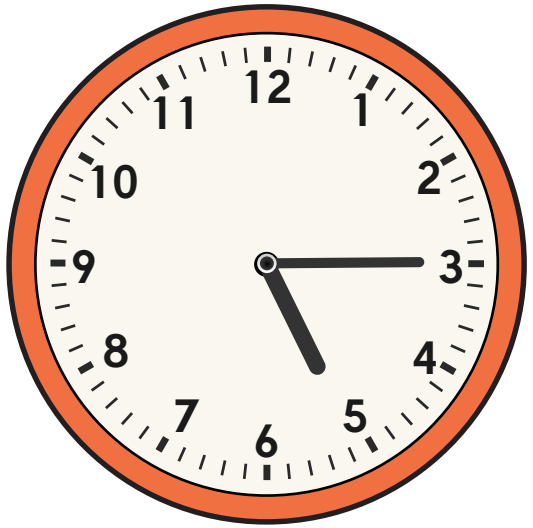

Quarter past five

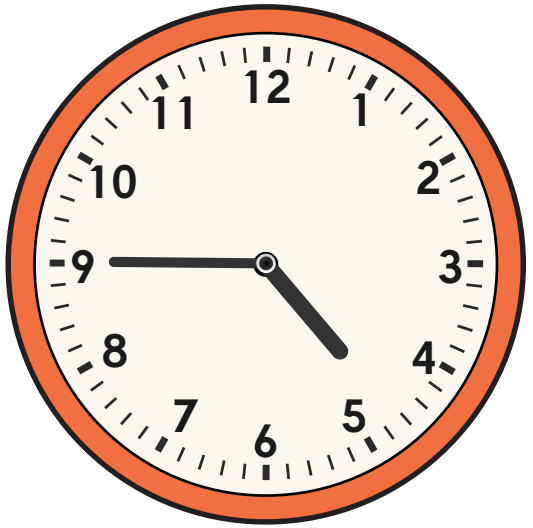

Quarter to five

Telling the time to five minutes

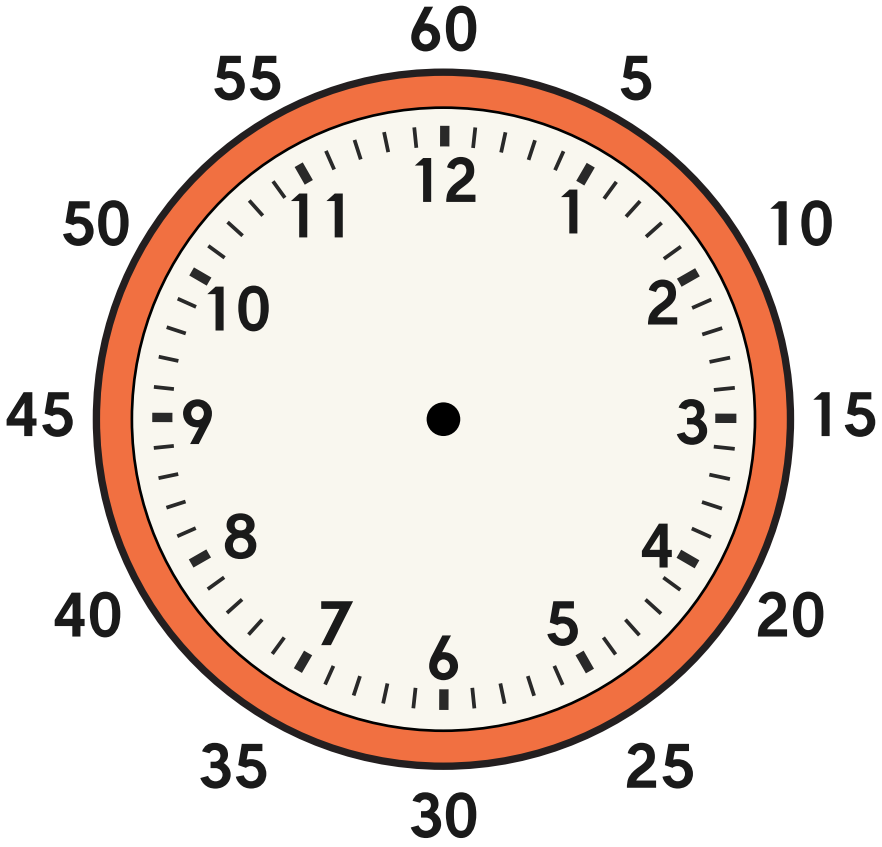

There are 60 minutes in one hour.
This is how long it takes the minute hand to get from 12 and travel clockwise all the way round back to 12.

Each number on the clock represents a five minute interval.

Telling the time to five minutes

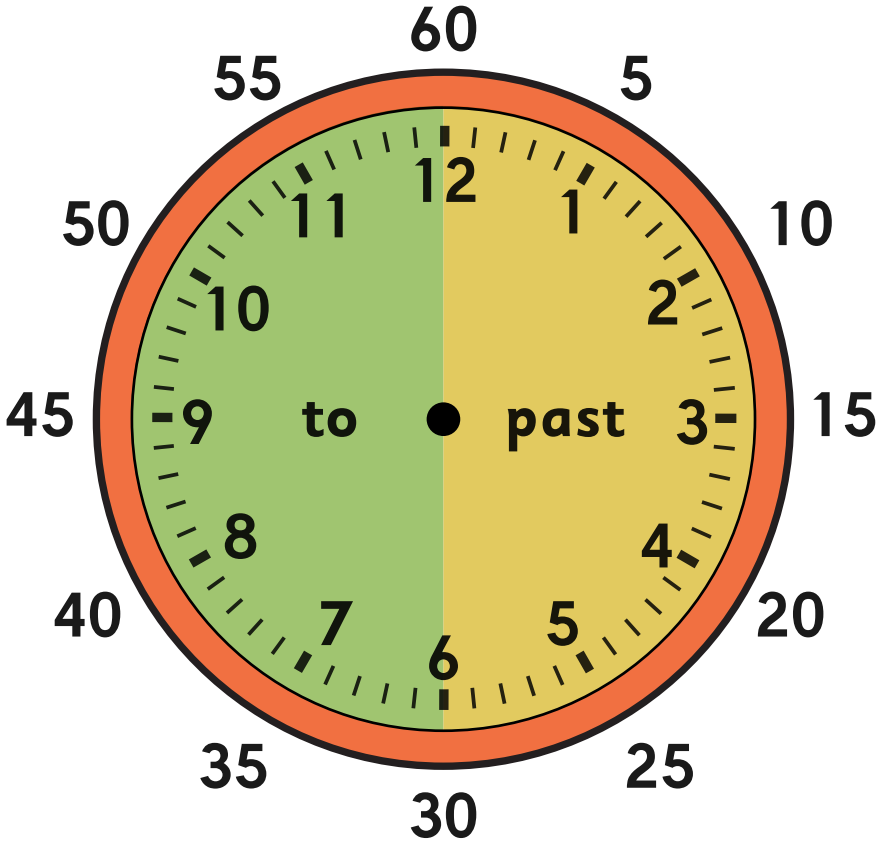

When we tell the time to five minutes, we will say either past or to.

e.g

five minutes past seven
or five minutes to seven.

Telling the time to five minutes

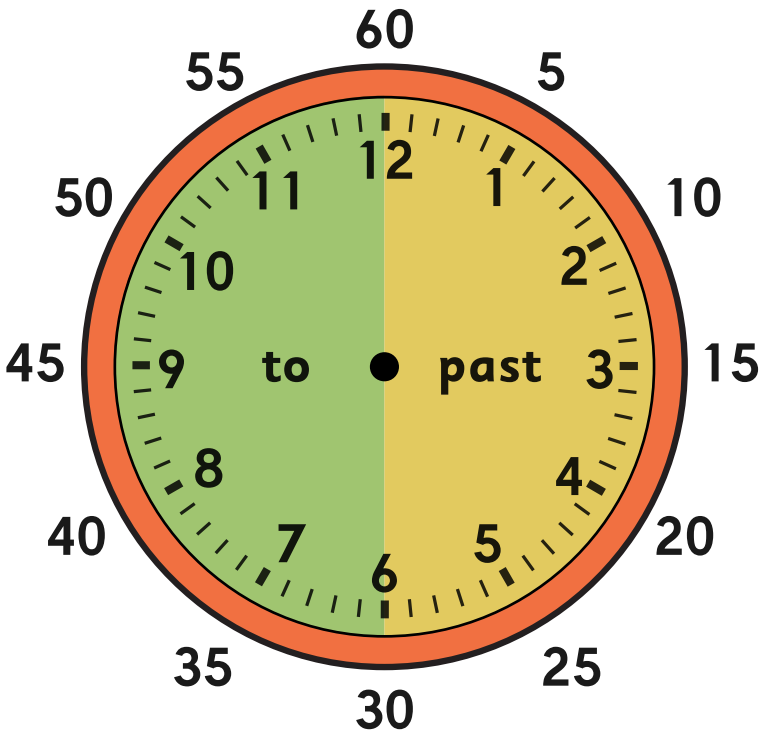

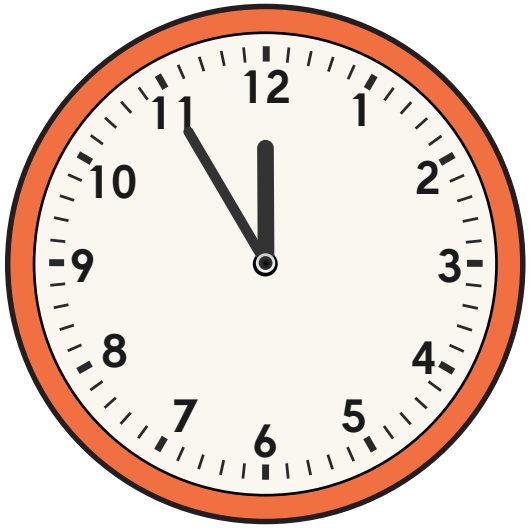

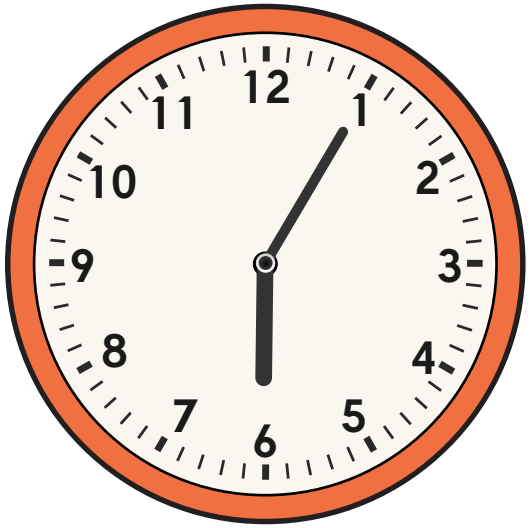

How would we say the times shown by the two clocks to the right?

Telling the time to five minutes

answers

How would we say the times shown by the two clocks to the right?

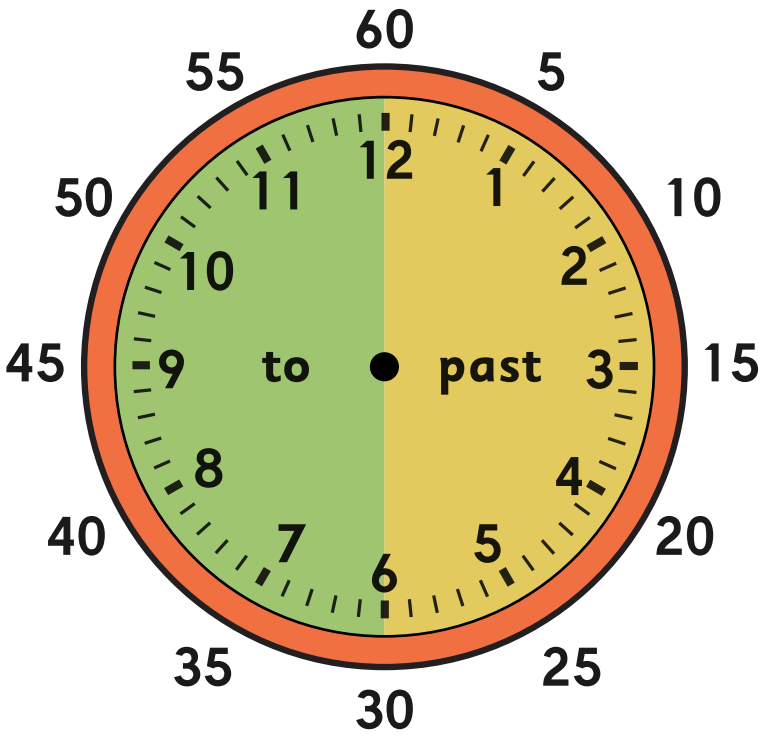

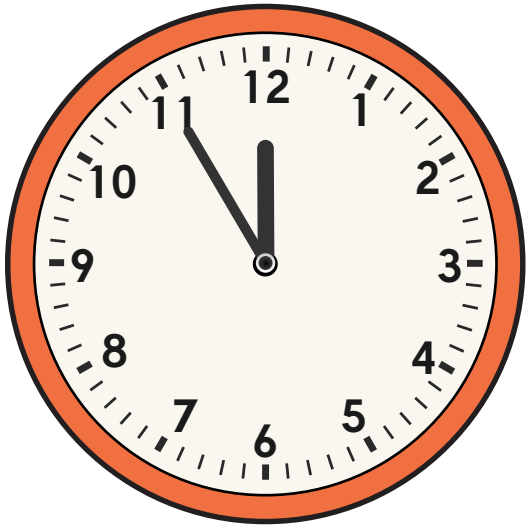

five minutes to twelve

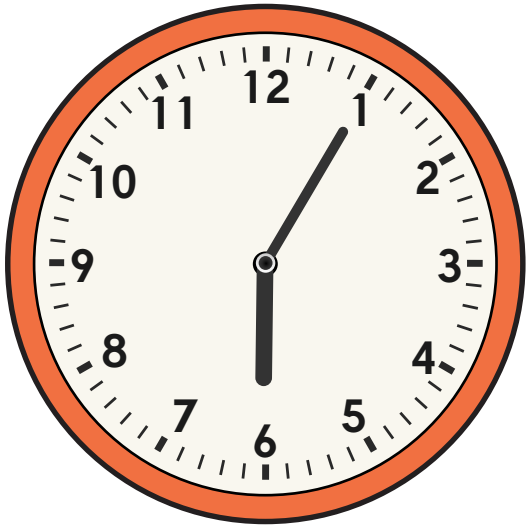

five minutes past six

Telling the time to five minutes

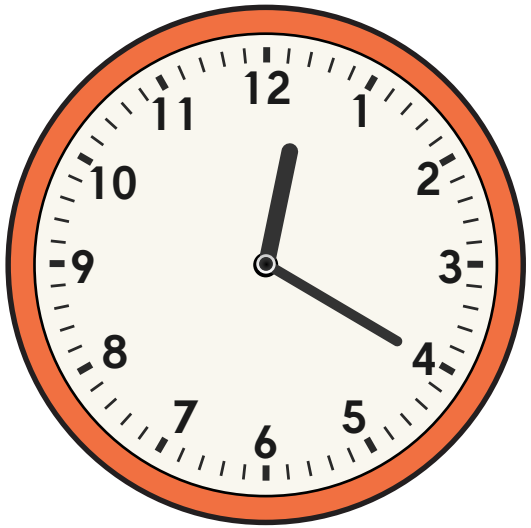

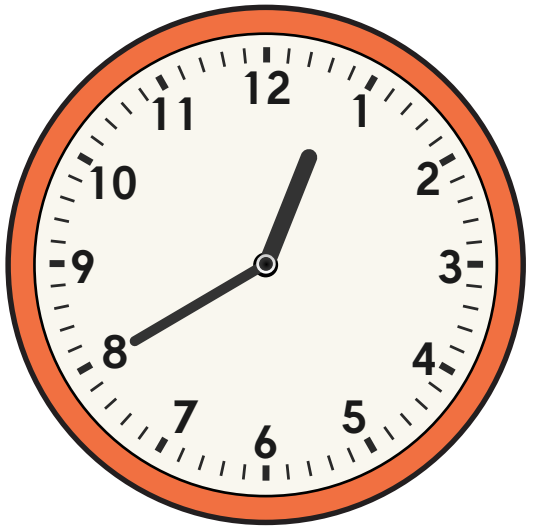

What time is being shown by the two clocks?

What do you notice about the hour hands?

Telling the time to five minutes

answers

The hour hand moves as well as the minute hand.
If it is minutes past, the hour hand will be closer to the hour just gone.
If it is minutes to, the hour hand will be closer to the next hour.

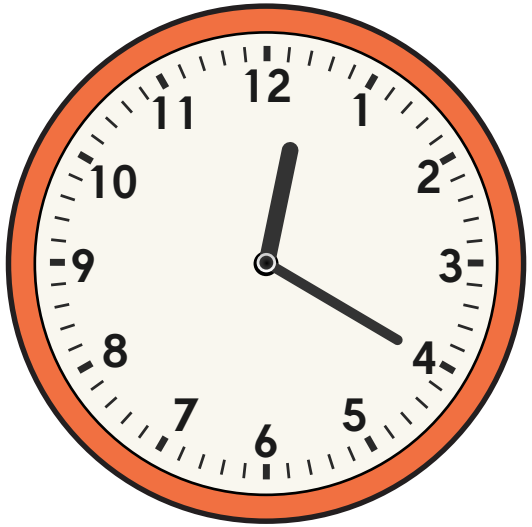

Twenty minutes past 12

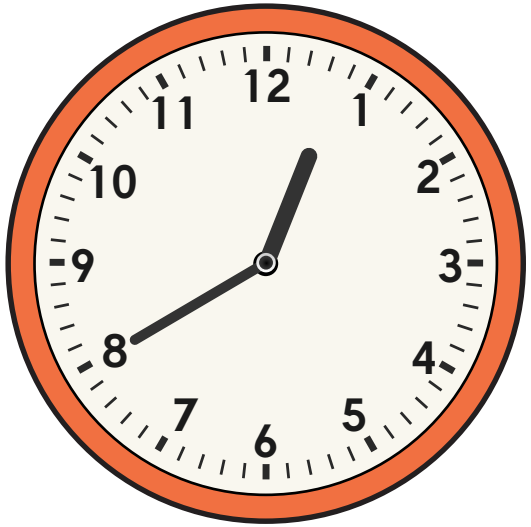

Twenty minutes to one

Telling the time to five minutes

Draw on the minute and hour hands to show the correct time.

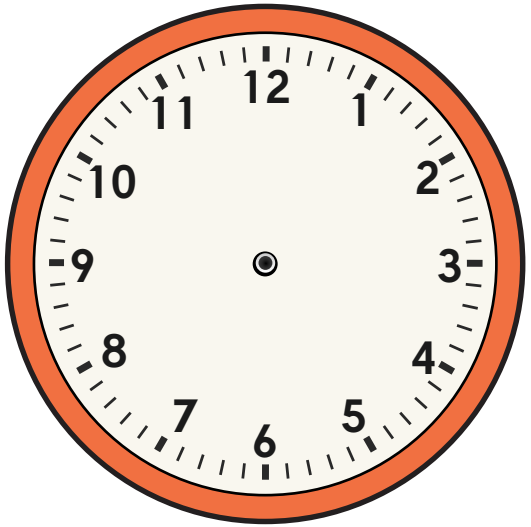

This clock should say five minutes to nine.

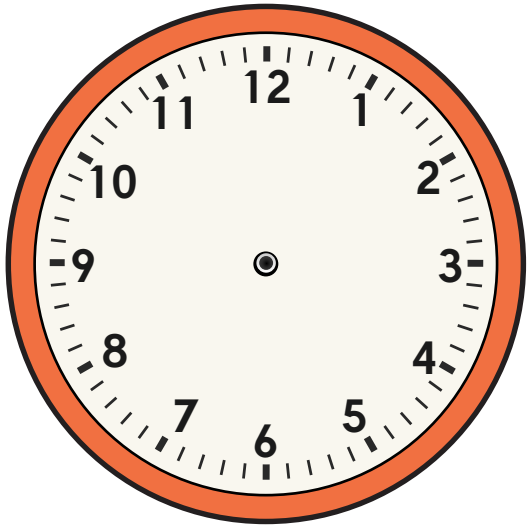

This clock should say twenty minutes past nine.

Telling the time to five minutes

answers

Draw on the minute and hour hands to show the correct time.

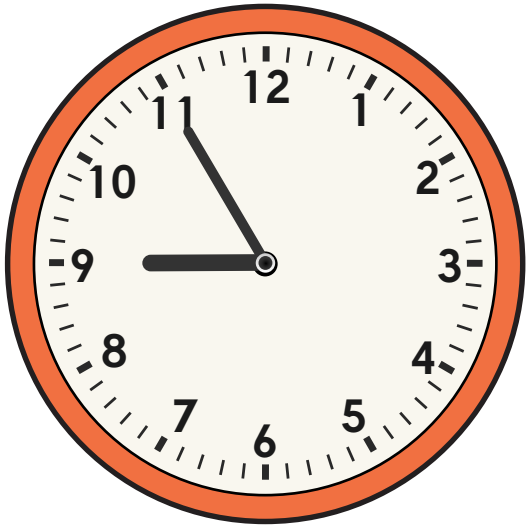

This clock should say five minutes to nine.

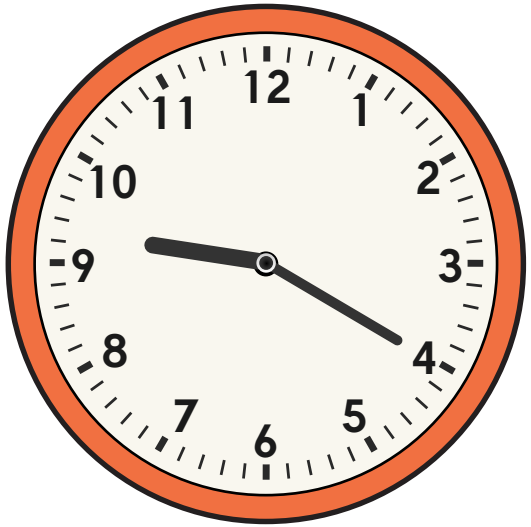

This clock should say twenty minutes past nine.

Spot the error

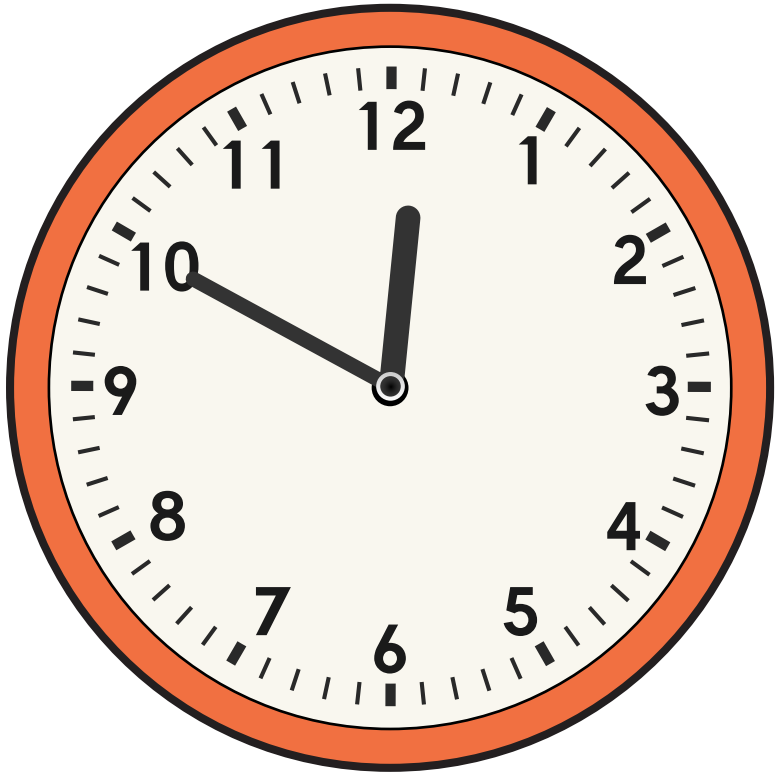

This clock is showing ten minutes to one.
There is something wrong with the hour hand.

Can you work out what it is?

Spot the error

answers

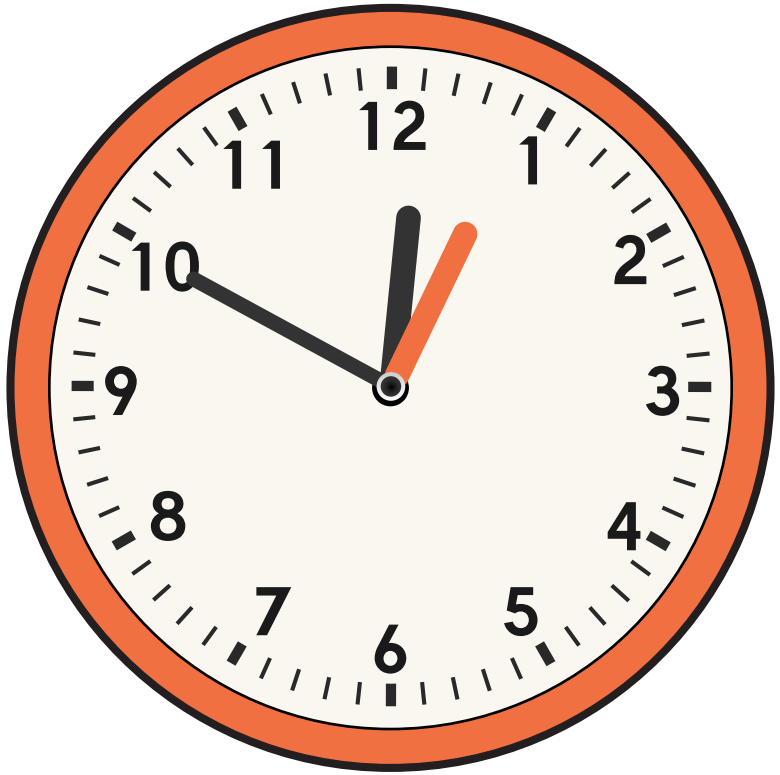

This clock is showing ten minutes to one.
There is something wrong with the hour hand.

Can you work out what it is?

The hour hand should be much closer to the next hour (one o'clock).

Your turn! Try the worksheet.

Telling the time to 5 minutes

2+2=4 Fluency

WT

grammarsaurus.co.uk

1)

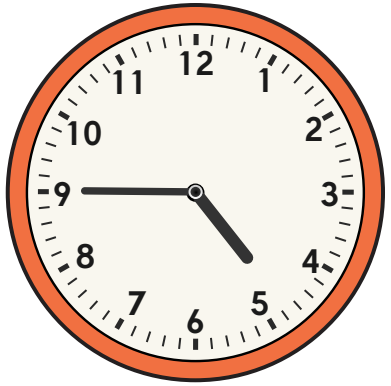

minute

hour

The _____ hand is the longer hand on a clock.

The _____ hand is the shorter hand on a clock.